Dagens Teori 1

navn: _____

dur- og molskalaer

Opgave 1: Notér de følgende durskalaer - brug faste fortegn

D-dur

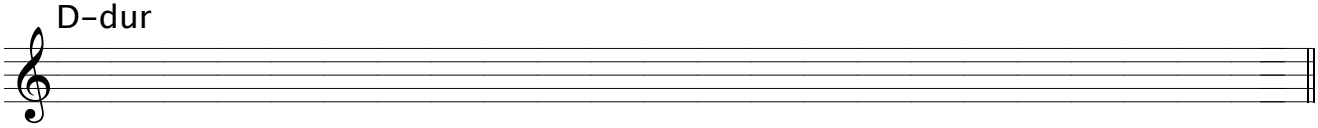

F-dur

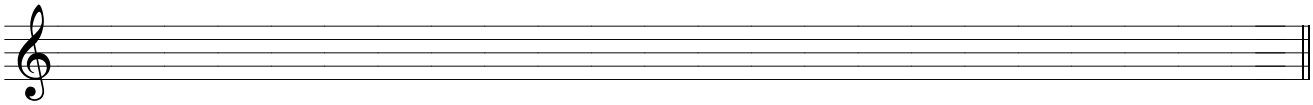

Eb-dur

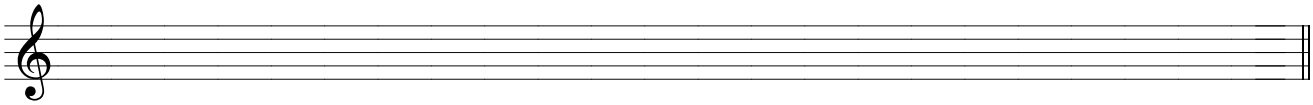

Opgave 2: Notér de følgende ren mol-skalaer - brug faste fortegn

C-mol

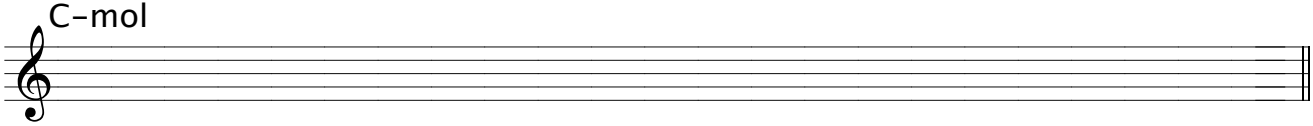

G-mol

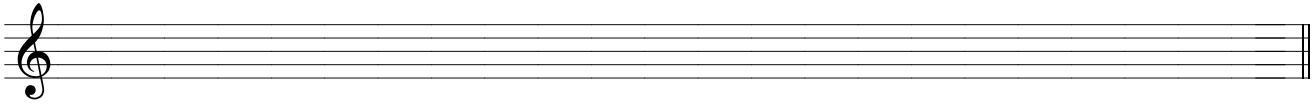

E-mol

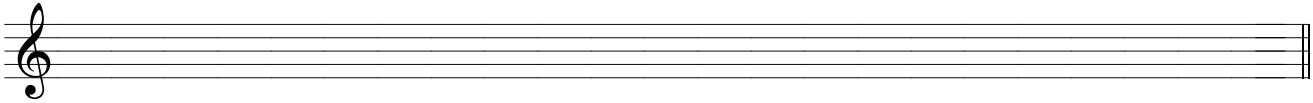

Opgave 3: Notér de følgende harmonisk mol-skalaer - brug faste og løse fortegn

C-mol harmonisk

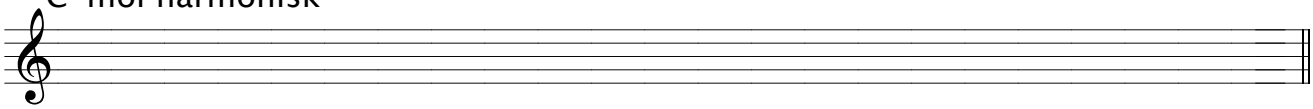

D-mol harmonisk

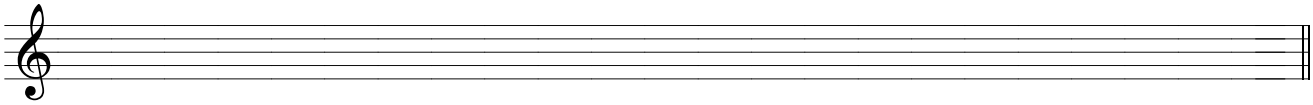

A-mol harmonisk

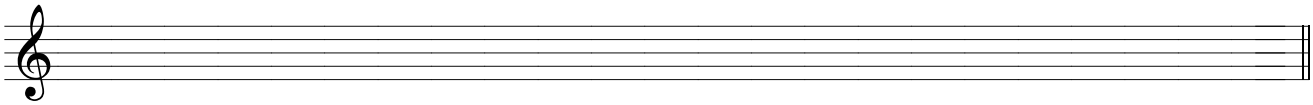